Football Counting to 20

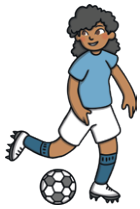

How many footballs can you count inside each goal? Count them carefully and write your total in the box.

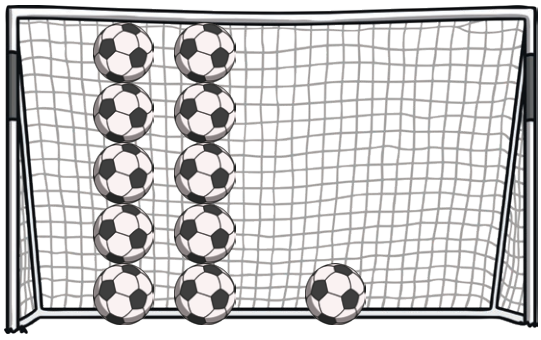

I counted ____ footballs.

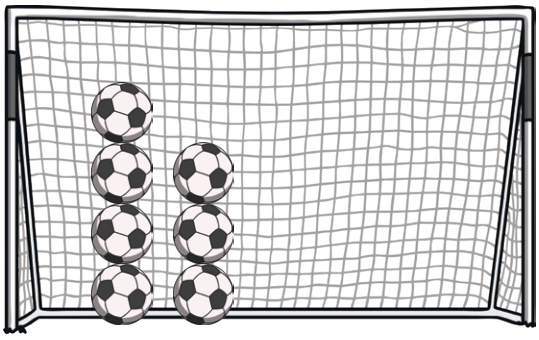

I counted ____ footballs.

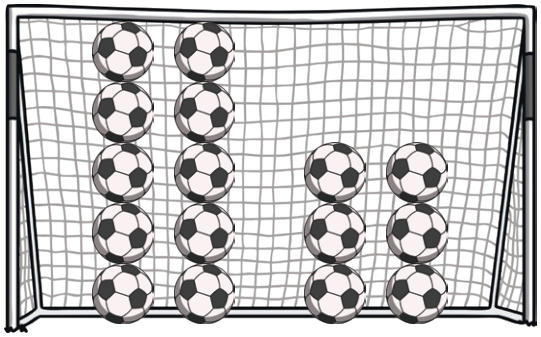

I counted ____ footballs.

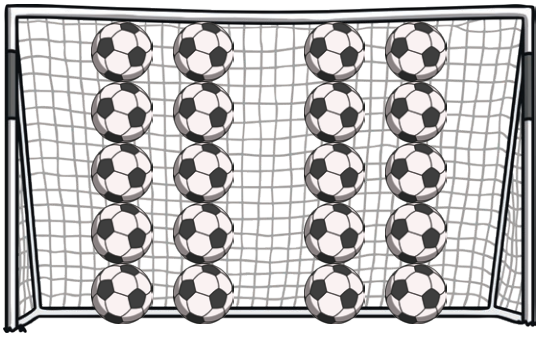

I counted ____ footballs.

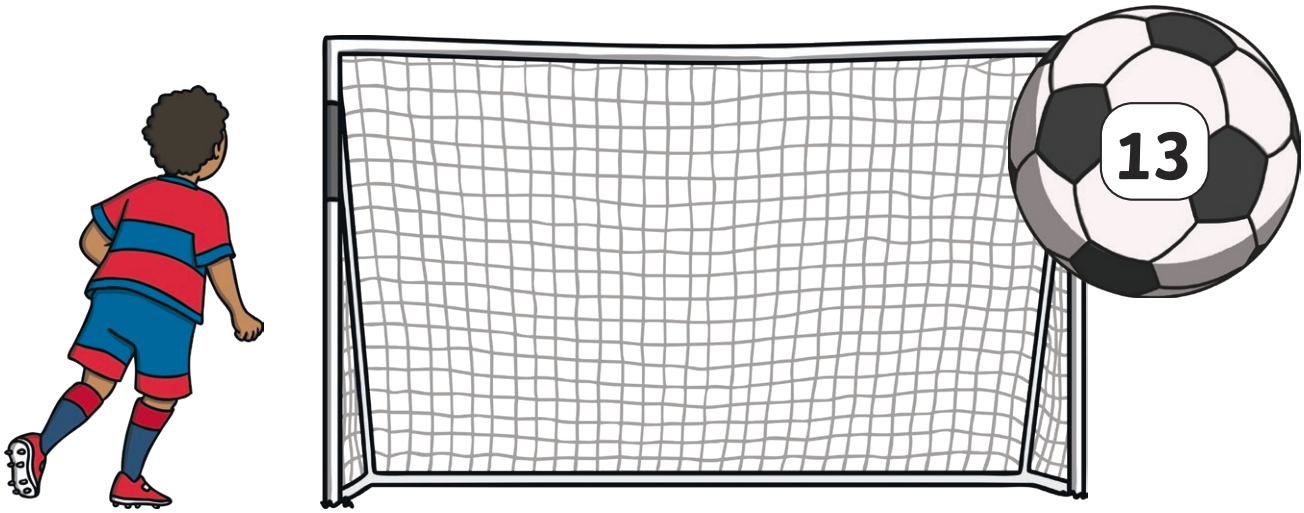

The footballer has scored 13 goals. Can you draw 13 footballs in the goal?